Identifying Horizontal Lines

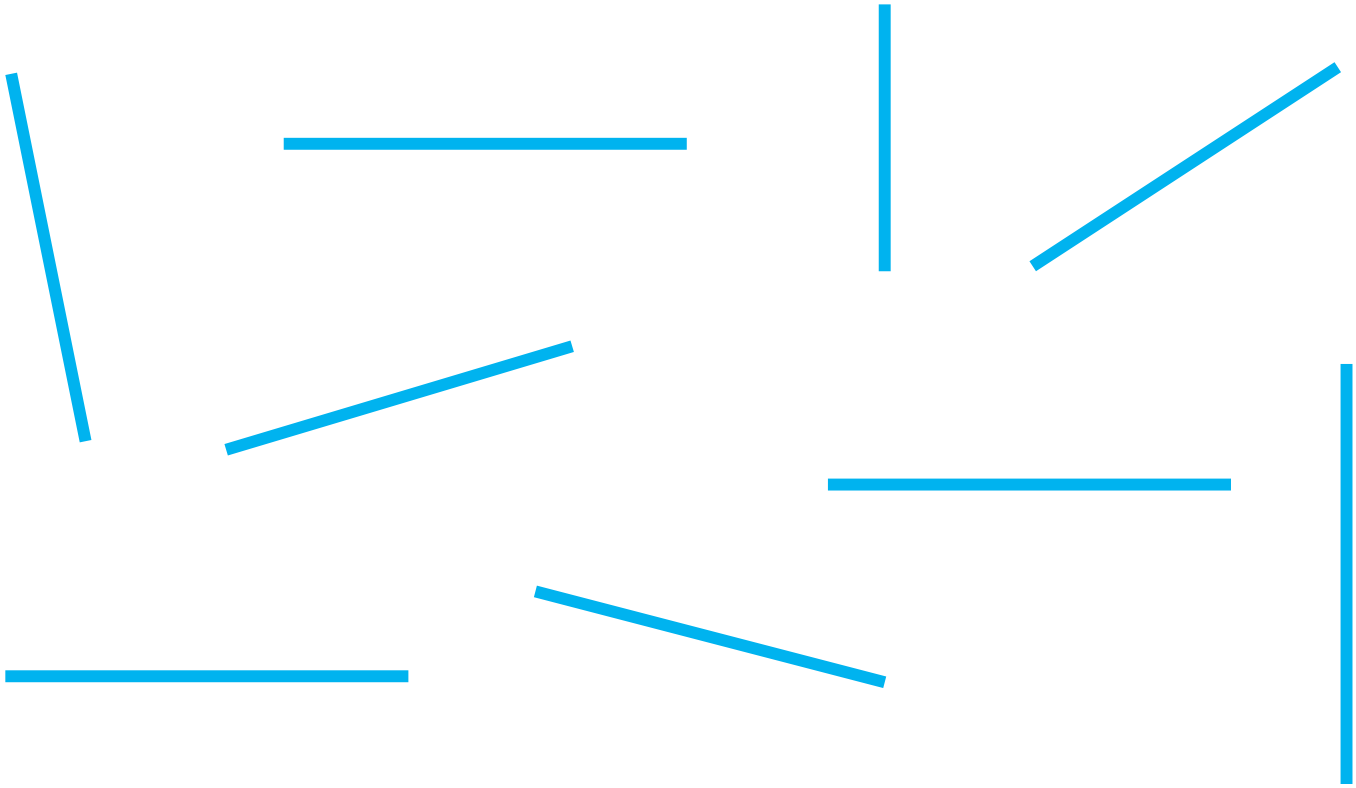

Can you draw a circle around all of the horizontal lines?

Can you draw **4** horizontal lines, of the following sizes :
6cm, 8cm, 12cm, 15cm?

Identifying Vertical Lines

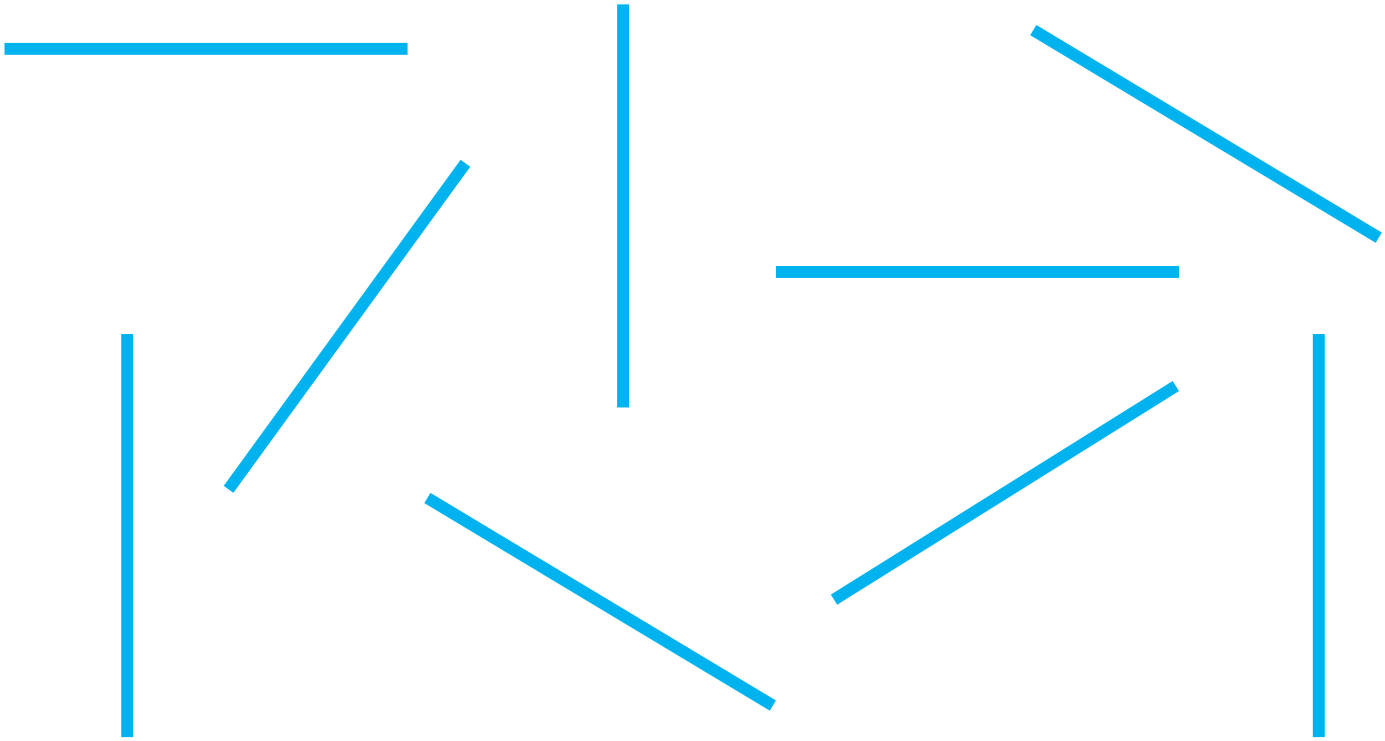

Can you draw a circle around all of the vertical lines?

Can you draw **4** vertical lines, of the following sizes :
4cm, 7cm, 9cm, 10cm?

Identifying Horizontal and Vertical Lines

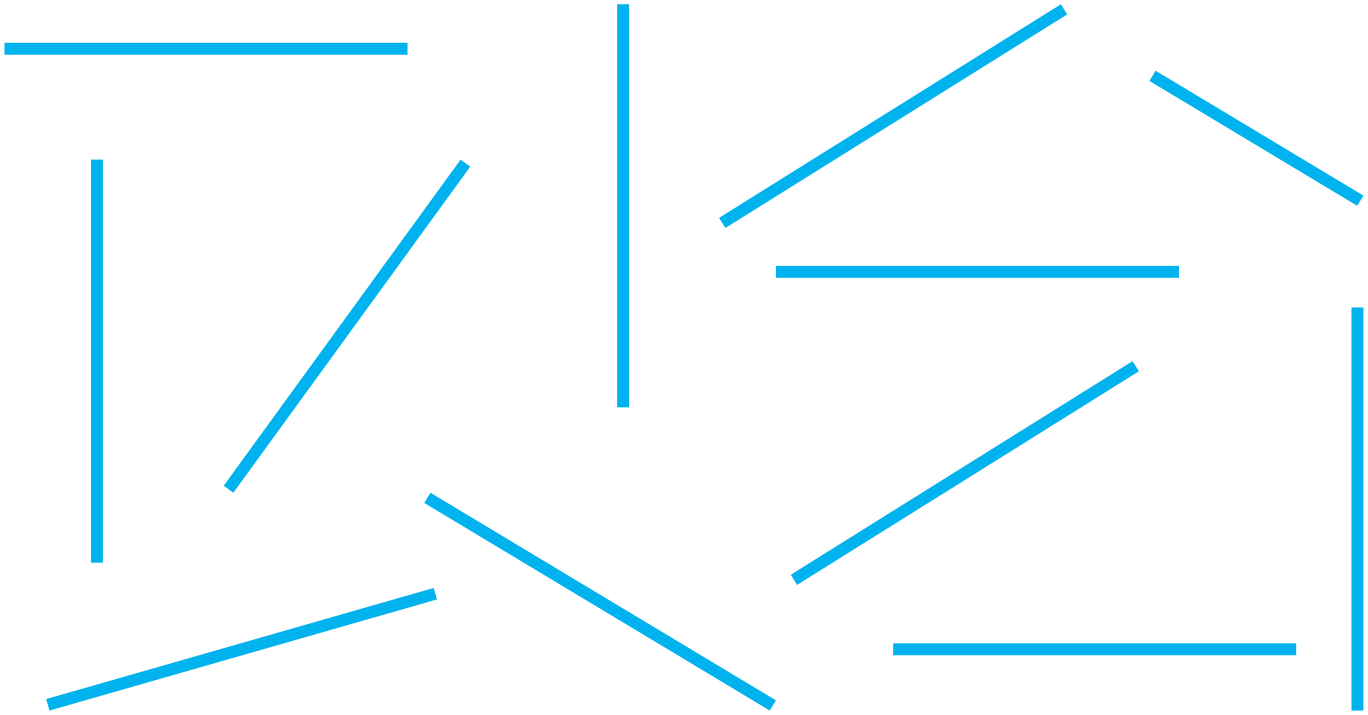

Can you draw a circle around all of the lines which are horizontal or vertical?

Can you draw a building using only horizontal and vertical lines?
Use a ruler.

Use one colour for horizontal and another for vertical. Complete the key below using the correct colours.

Horizontal = ☐ Vertical = ☐

Identifying Horizontal, Vertical and Diagonal Lines

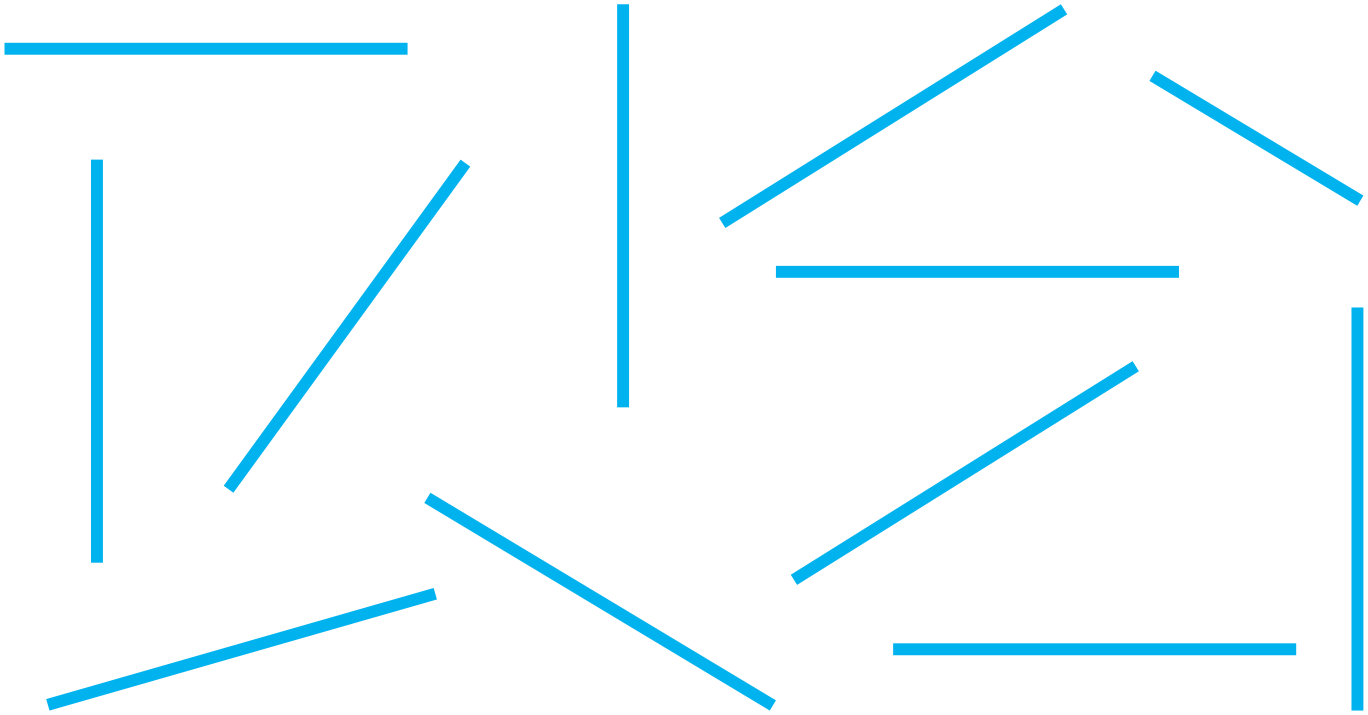

Can you draw a circle around all of the lines which are horizontal or vertical?

Can you draw a building using only horizontal, vertical and diagonal lines? Use a ruler.

Use different colours for horizontal, vertical and diagonal. Complete the key below using the correct colours.

Horizontal = ☐ Vertical = ☐ Diagonal = ☐